Ergänze die richtige Zahl!

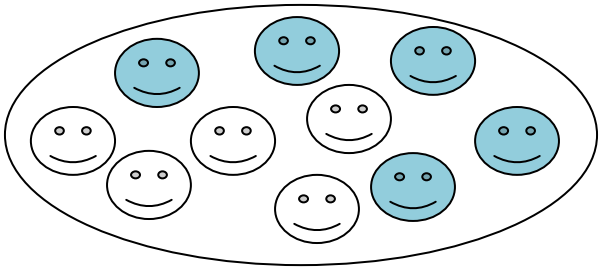

5 + ___ = 10

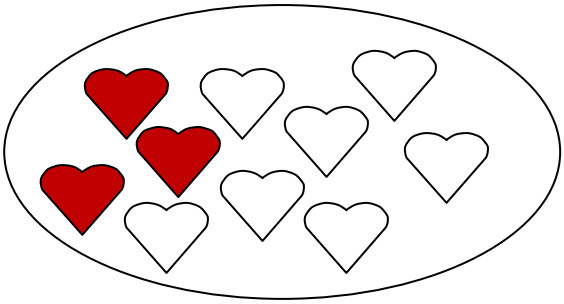

3 + ___ = 10

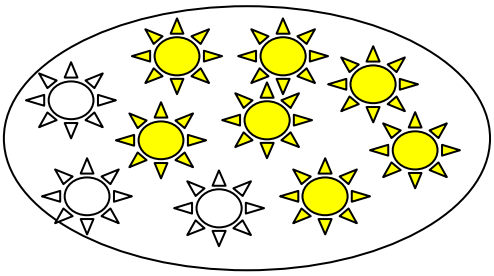

7 + ___ = 10

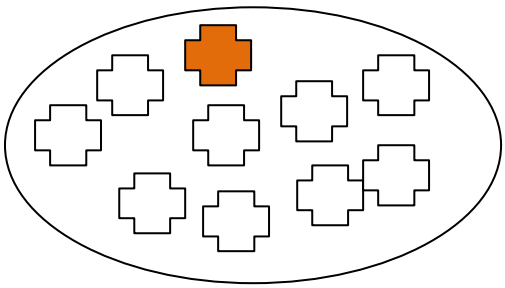

1 + ___ = 10

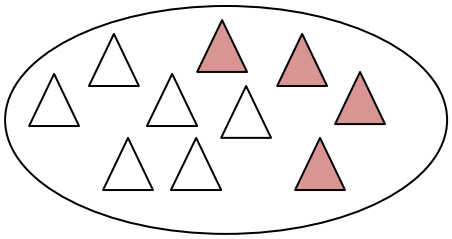

4 + ___ = 10

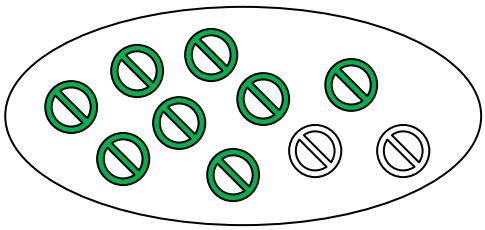

8 + ___ = 10

© Katrin Reiner
Diplomierte Legasthenietrainerin