Mathe AB: Mengen erfassen – **umkreise immer 2 Würfel:**

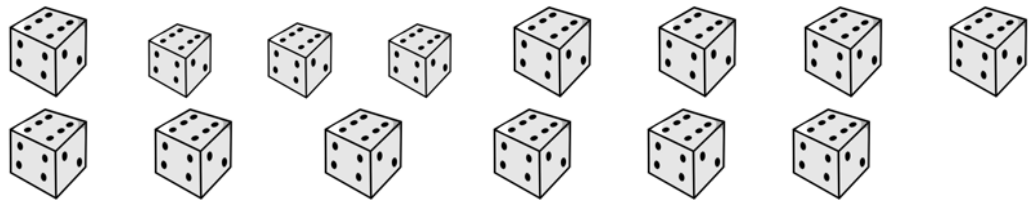

Umkreise immer 3 Autos:

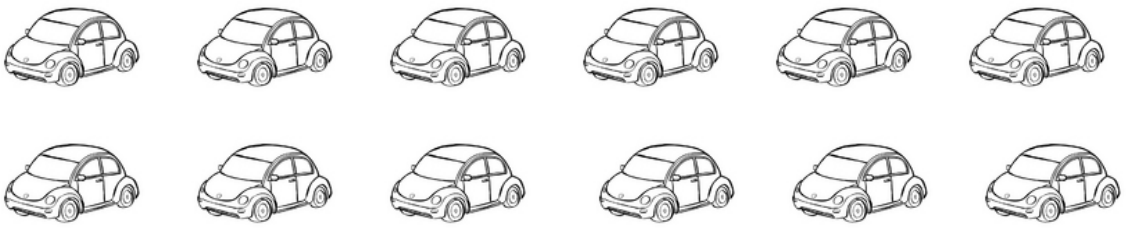

Umkreise immer 4 Blumen:

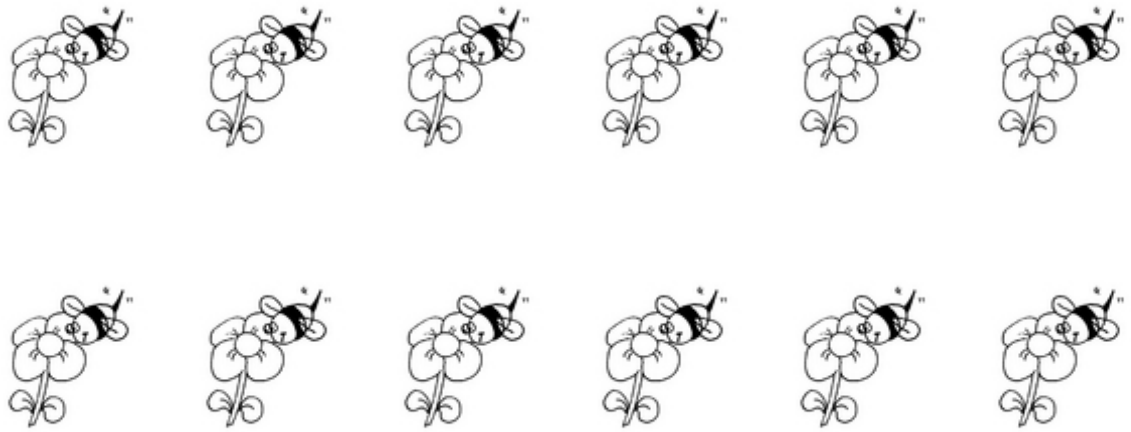

Umkreise immer 5 Äpfel:

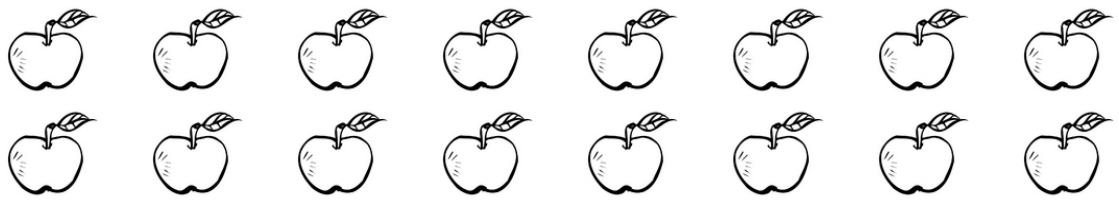

Umkreise immer 4 Lachgesichter!

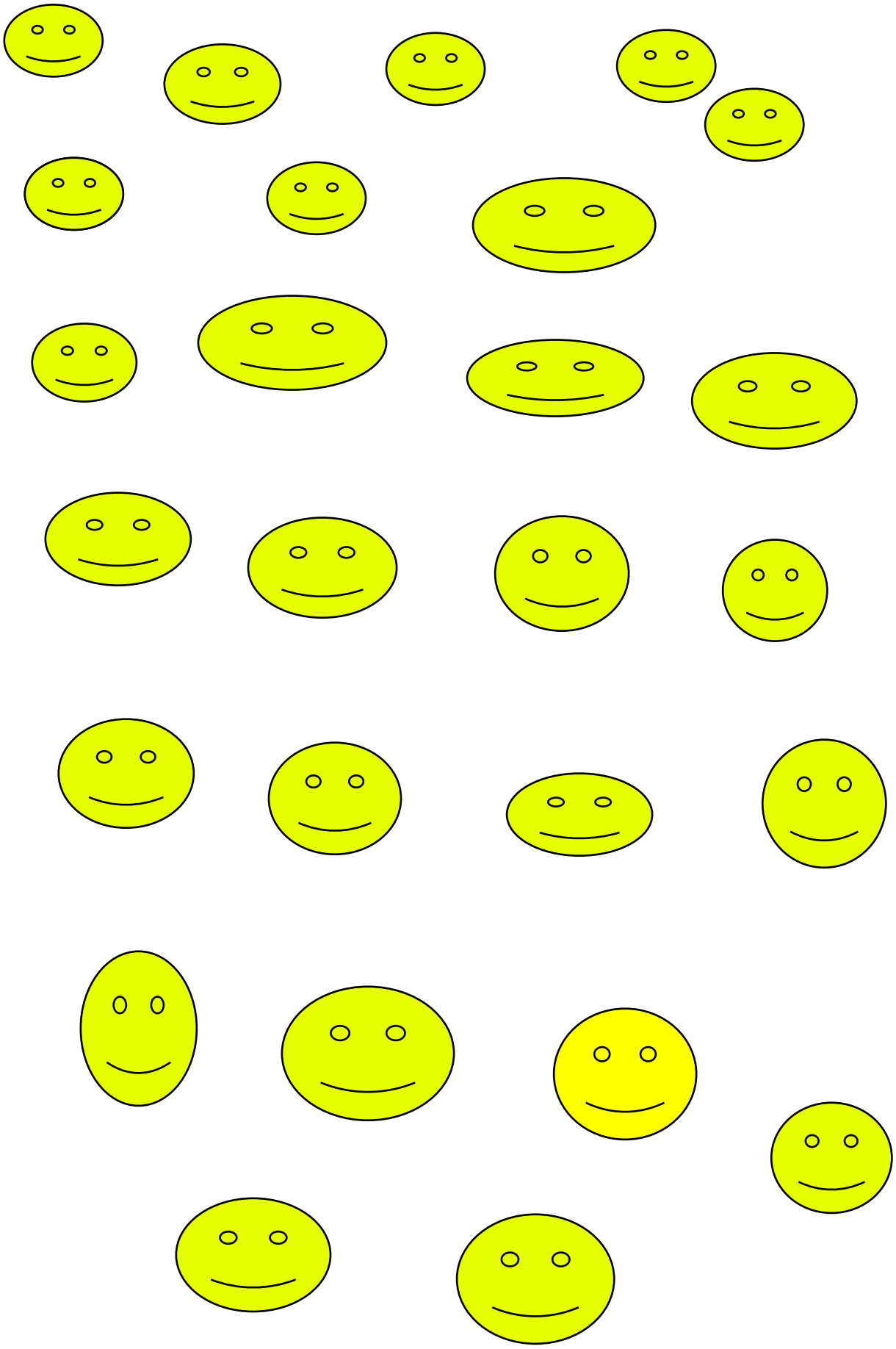

Pflücke immer 8 Blumen!

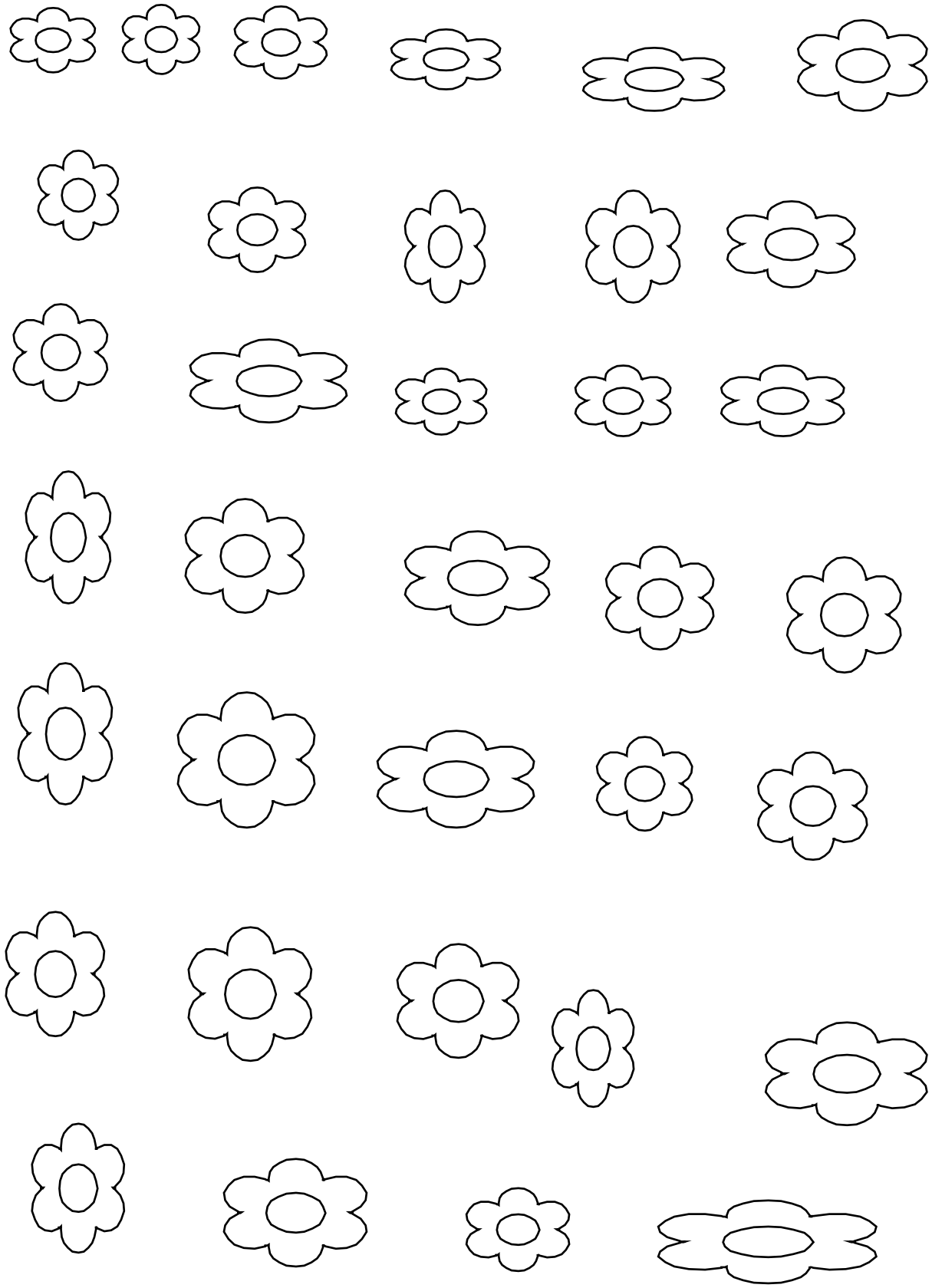

Wie viele Blumensträuße hast du gepflückt?