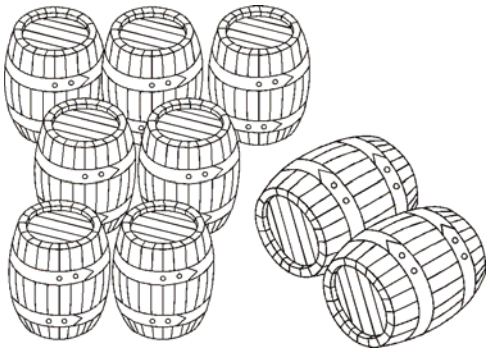

<u>Minusrechnung:</u> Schreibe die Rechnung und das Ergebnis

9 – 2 = 7

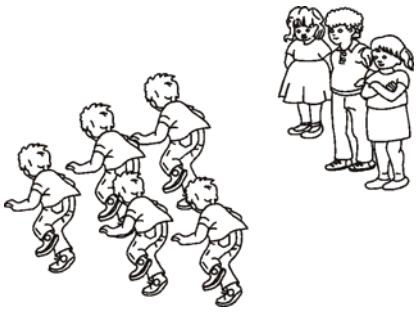

_____

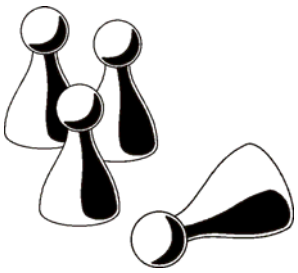

_____

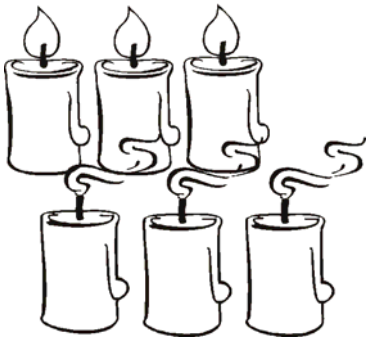

_____

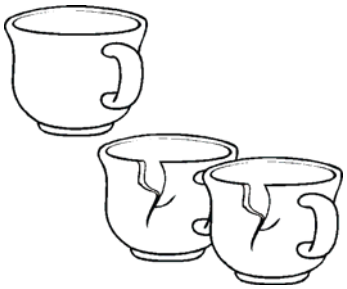

_____

Wie viel sind es zusammen?

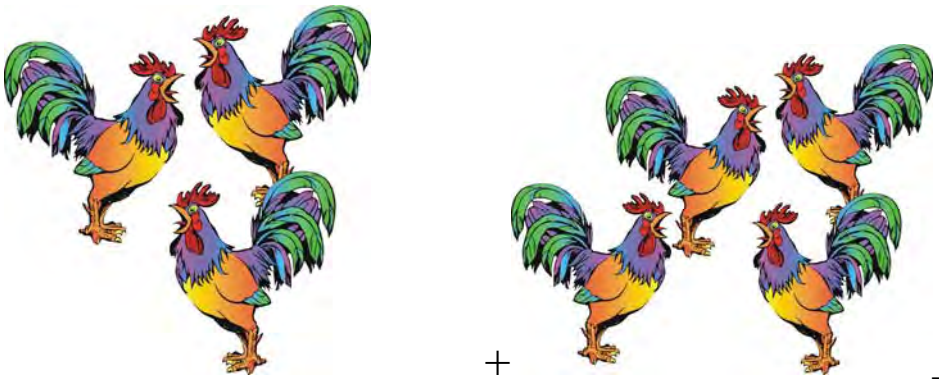

+ _____

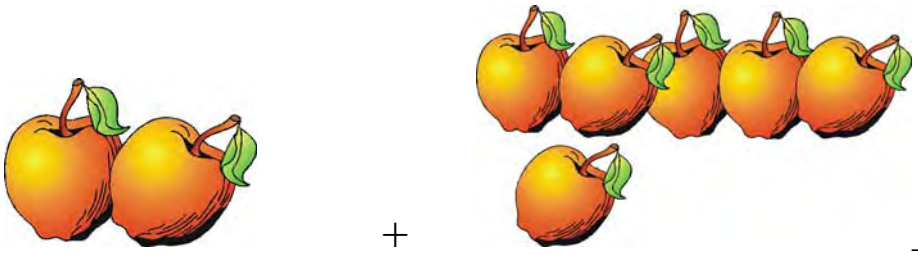

+ _____

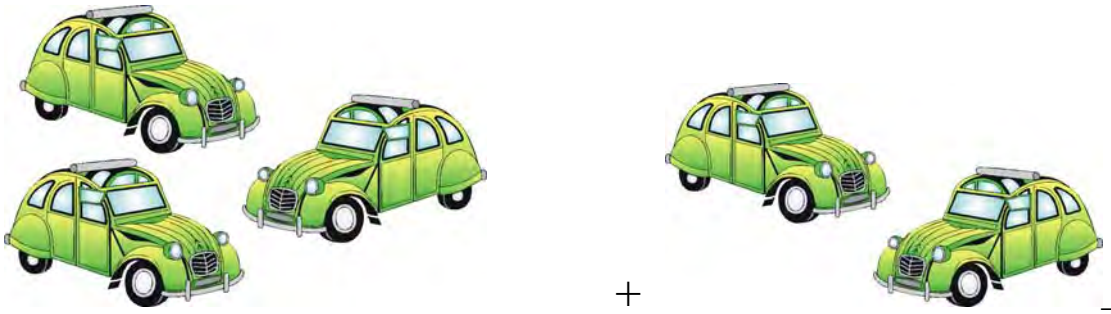

+ _____

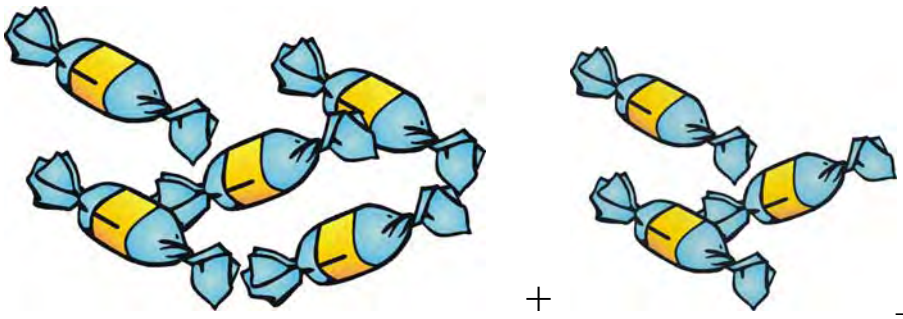

+ _____

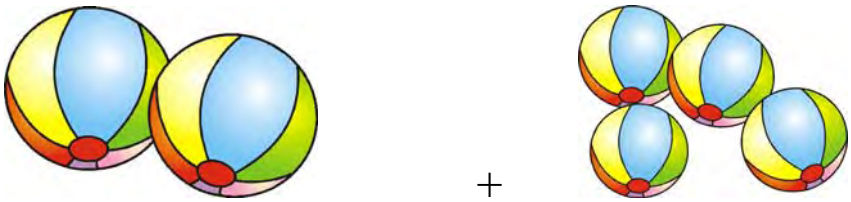

+ _____