SCHÜTTEL - BOX

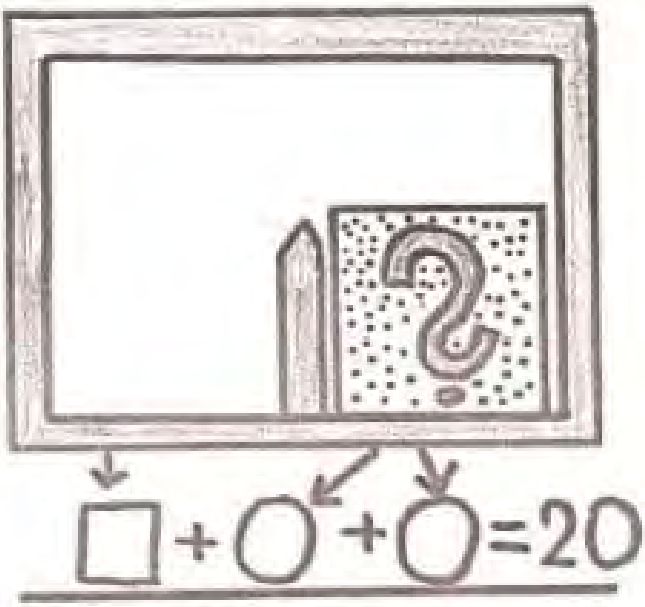

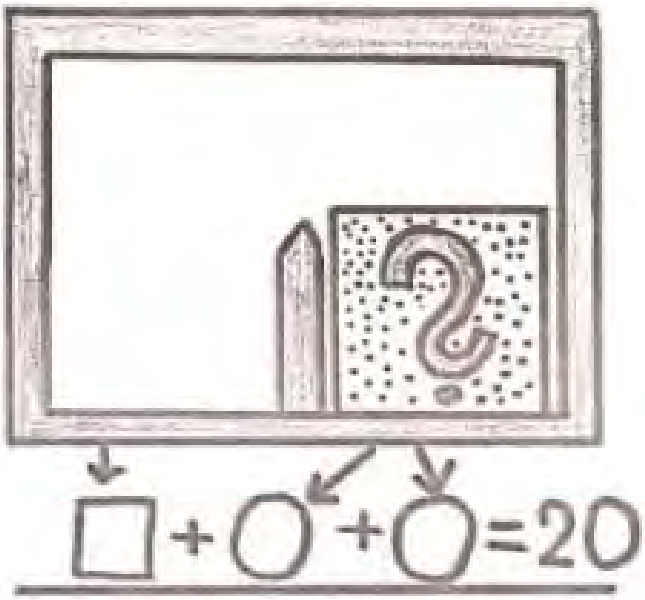

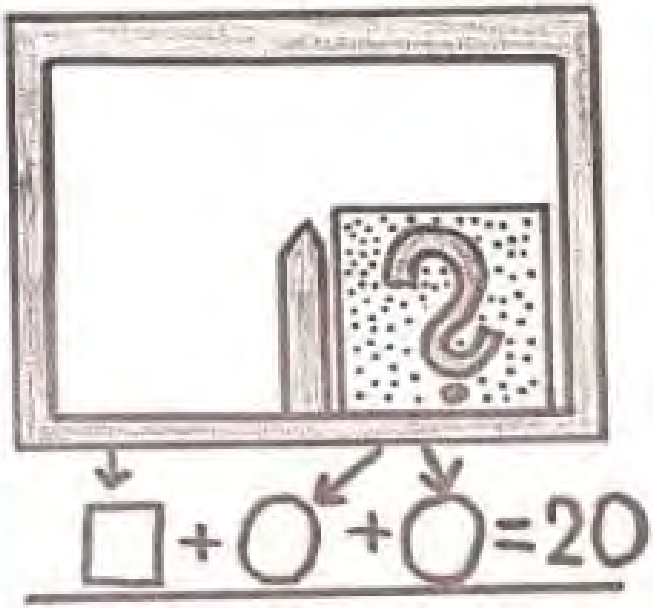