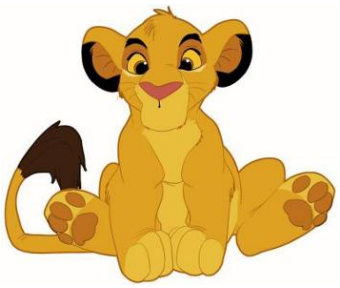

Wie viele Löwen befinden sich in jedem Kreis? Schreibe die richtige Zahl dazu!

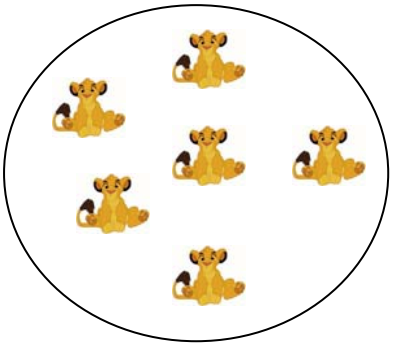

_____

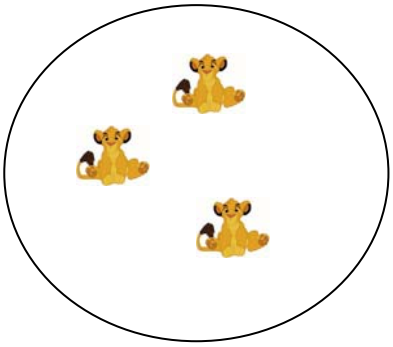

_____

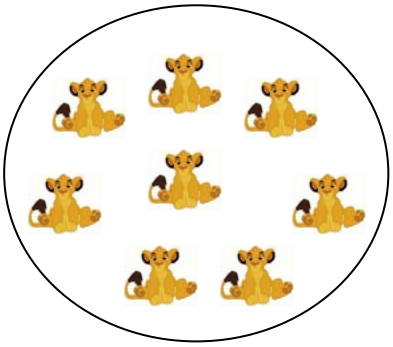

_____

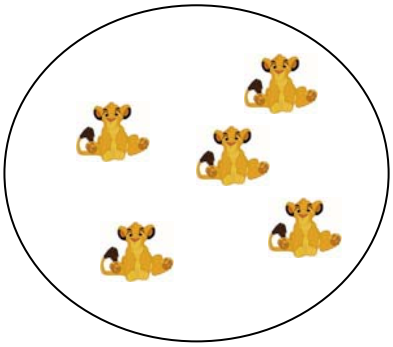

_____

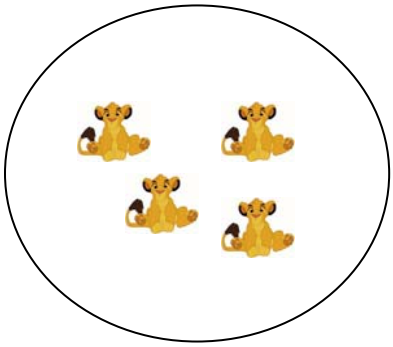

_____

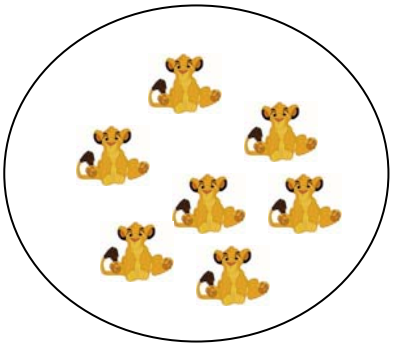

_____

© Eva Reiter