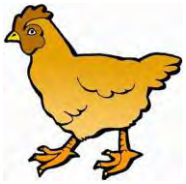

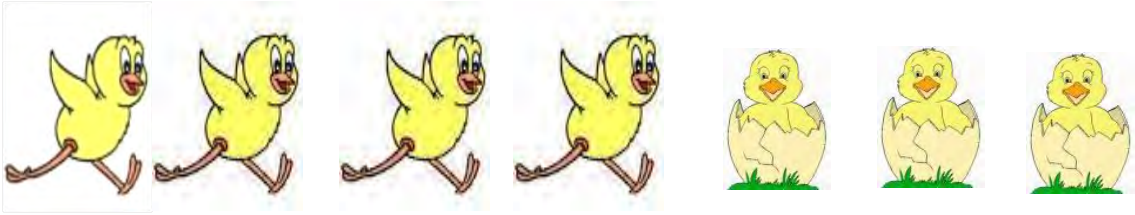

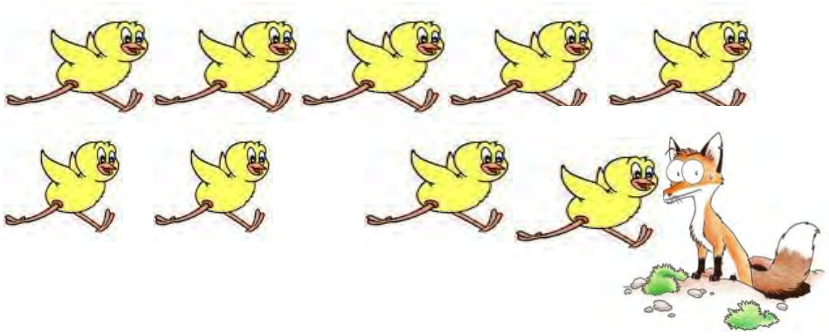

Wie viele Kücken hat die Henne?
Schreibe als Rechenaufgabe!